6th WORLD UNIVERISTY ANATOMY CHALLENGE 2017

Sample Questions

DOCTORS ACADEMY
BETTER EDUCATION. BETTER HEALTH.

Scoring System

- You will get 10 points for a correct answer.
- Quizmaster's discretion will be used for incomplete answers or arbitration.
- Incorrect answer will lead to a deduction of 2 points.
- A delay greater than 3 seconds to provide the correct answer (countdown starts) after pressing the buzzer will result in a penalty of 2 points.
- A delayed incorrect answer will result in a total deduction of 4 points.
- Back to question for full points.

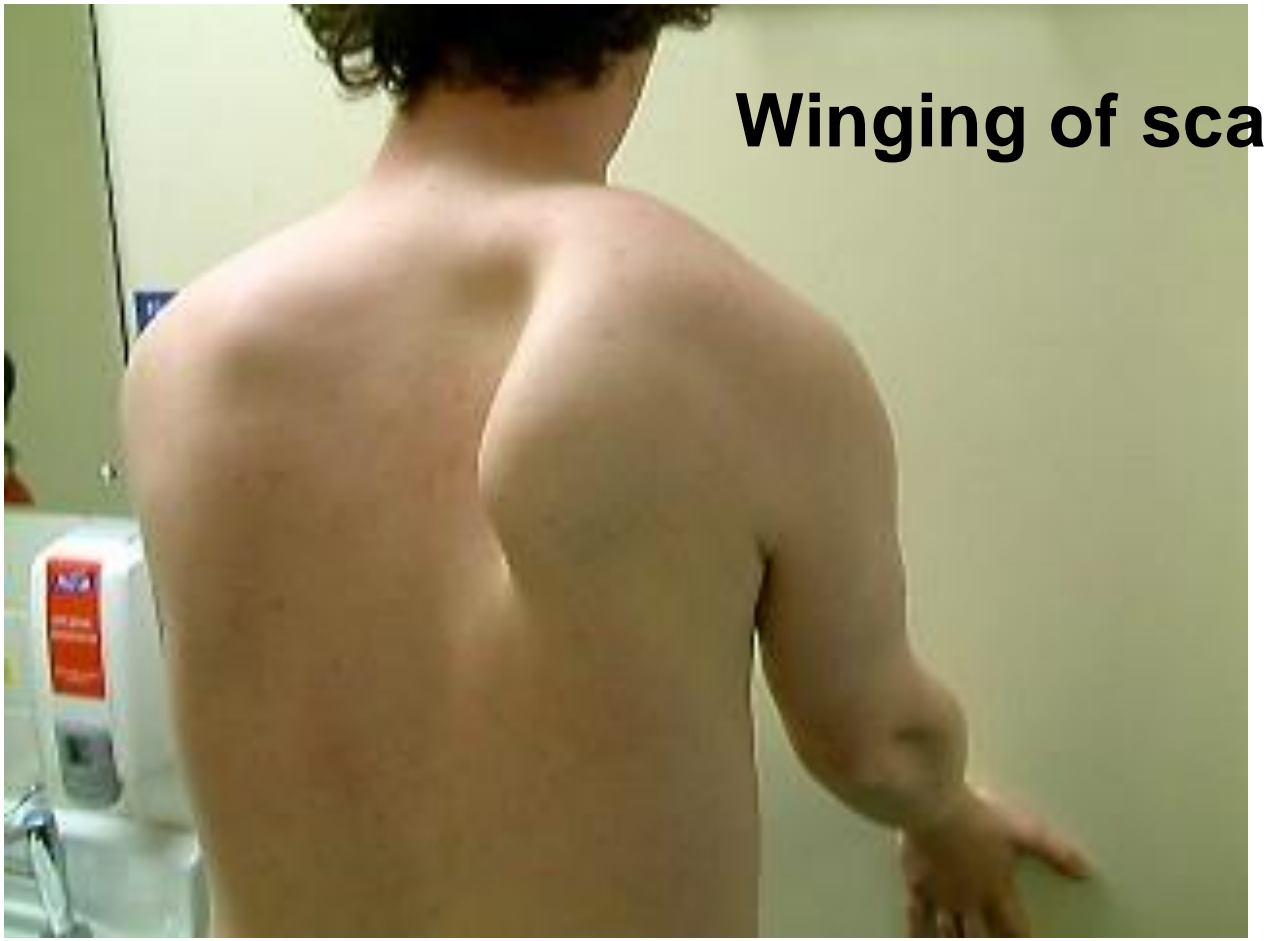

What is the root value of the nerve that may be injured to result in the above clinical sign?

DOCTORS ACADEMY
BETTER EDUCATION. BETTER HEALTH.

Placement of ECG leads

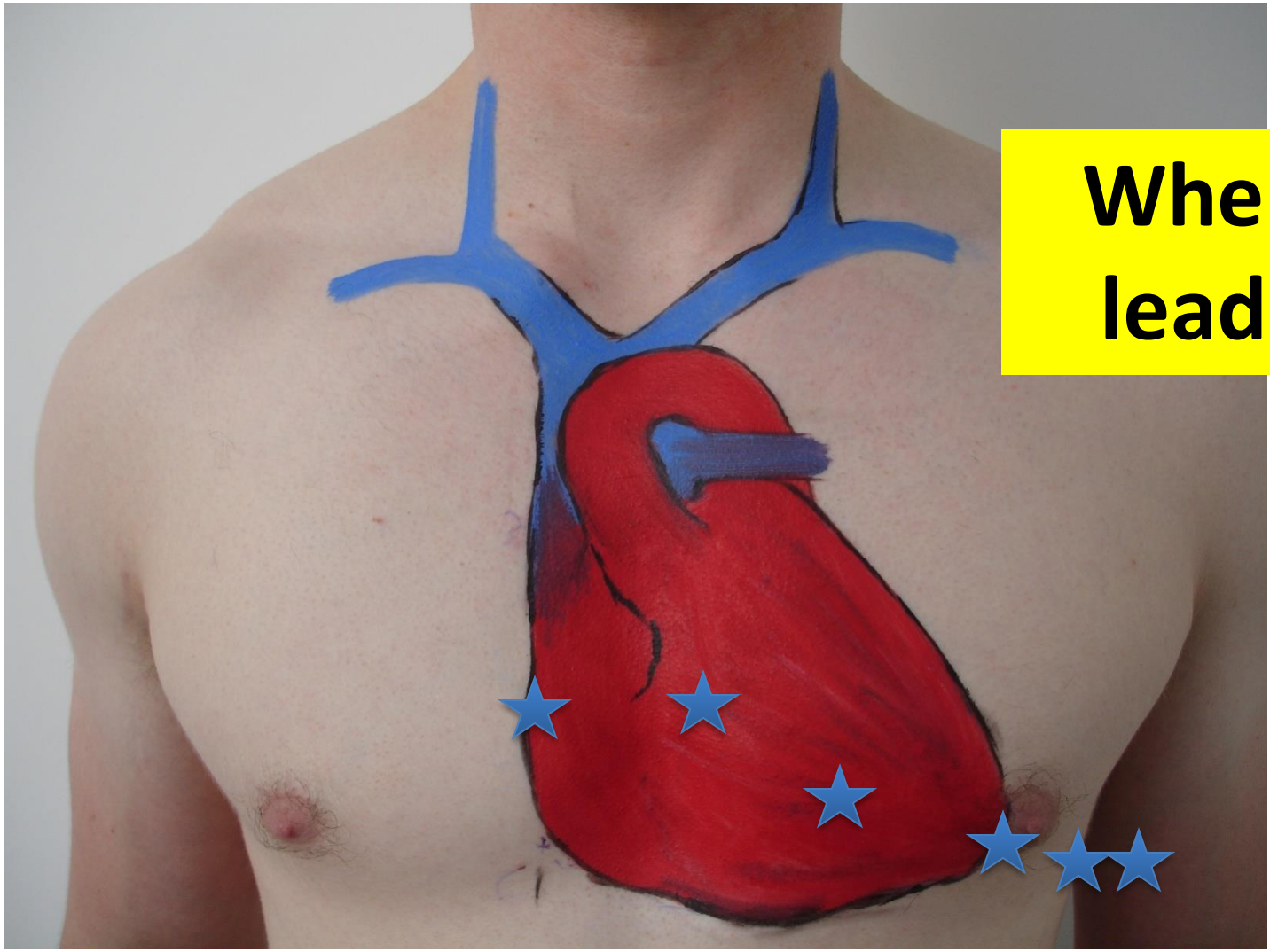

Where is 'V5' lead placed?

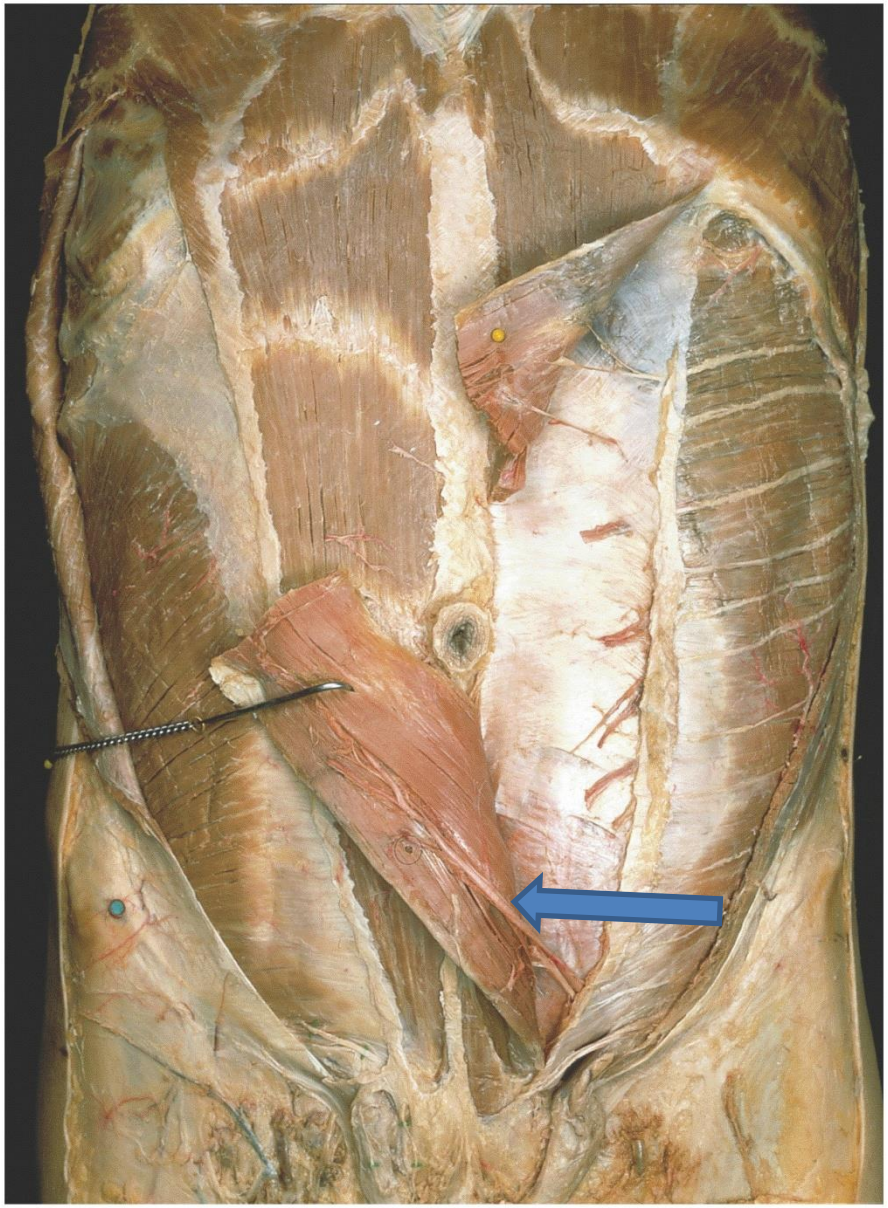

DOCTORS ACADEMY

BETTER EDUCATION. BETTER HEALTH.

Copyright © 2011 Wolters Kluwer Health | Lippincott Williams & Wilkins

Name the type of hernia that presents medial to the indicated vessel.

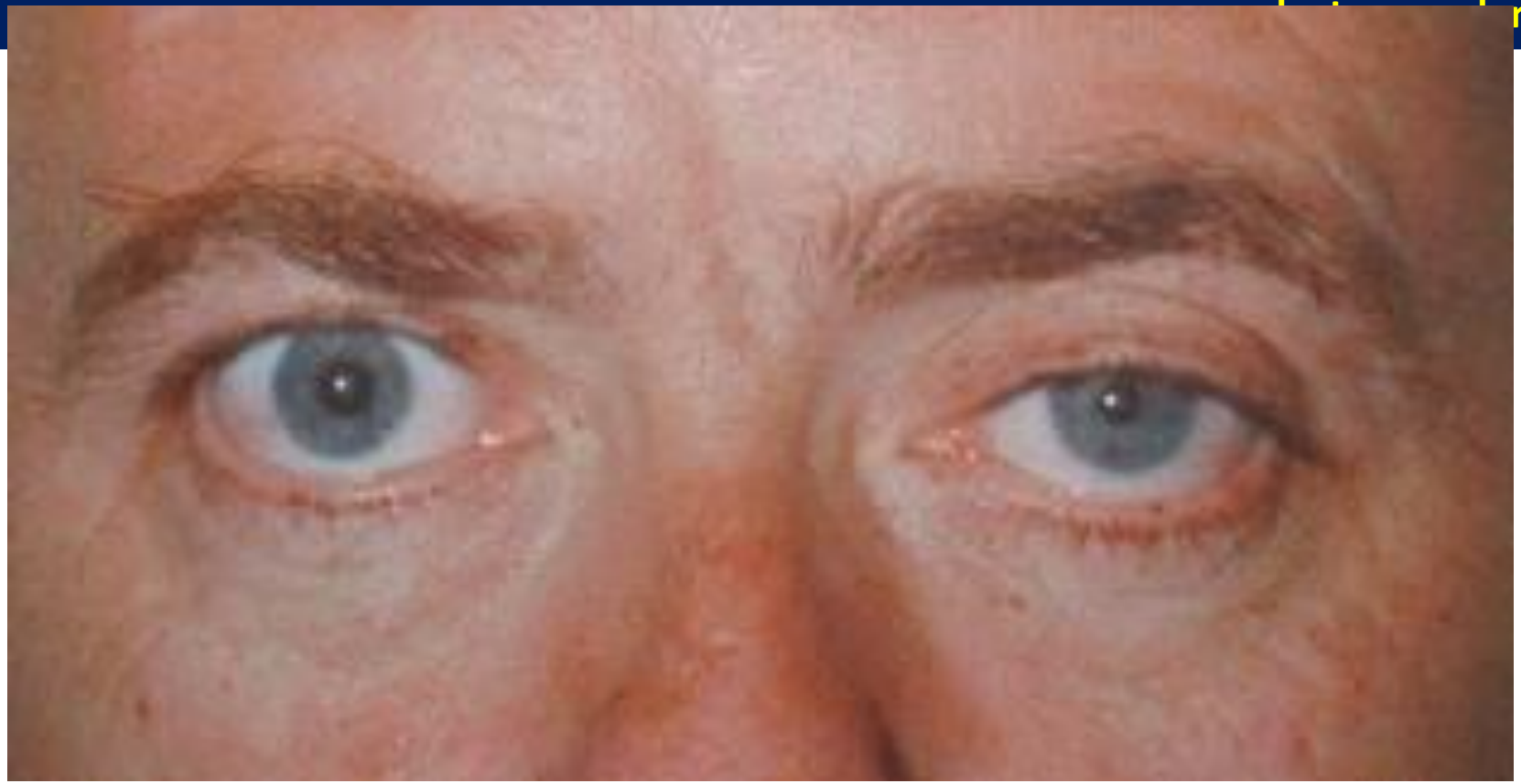

DOCTORS ACADEMY

BETTER EDUCATION. BETTER HEALTH.

This 57-year-old man with tumour of the apex of the left lung presents with paralysis of the lower trunk of the brachial plexus, anhidrosis and this eye sign (left). What is the diagnosis?

DOCTORS ACADEMY
BETTER EDUCATION. BETTER HEALTH.

Spot the arterial pathology

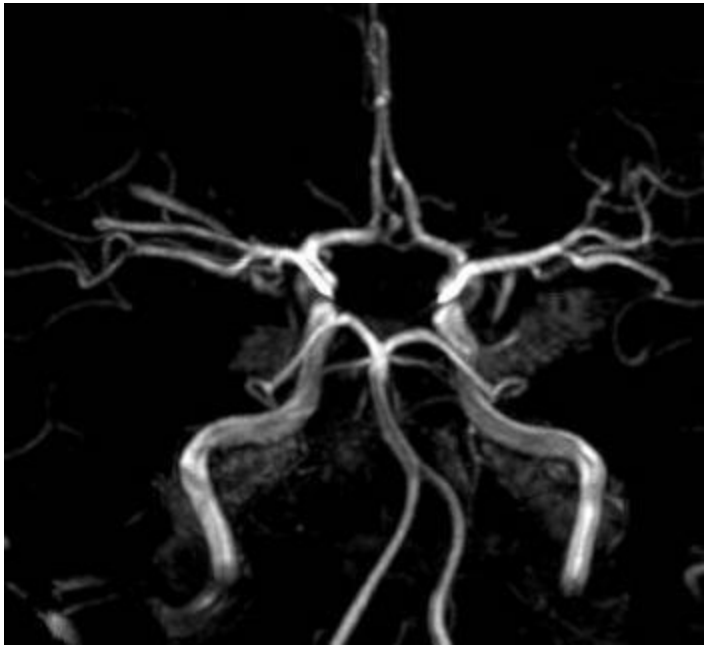

A

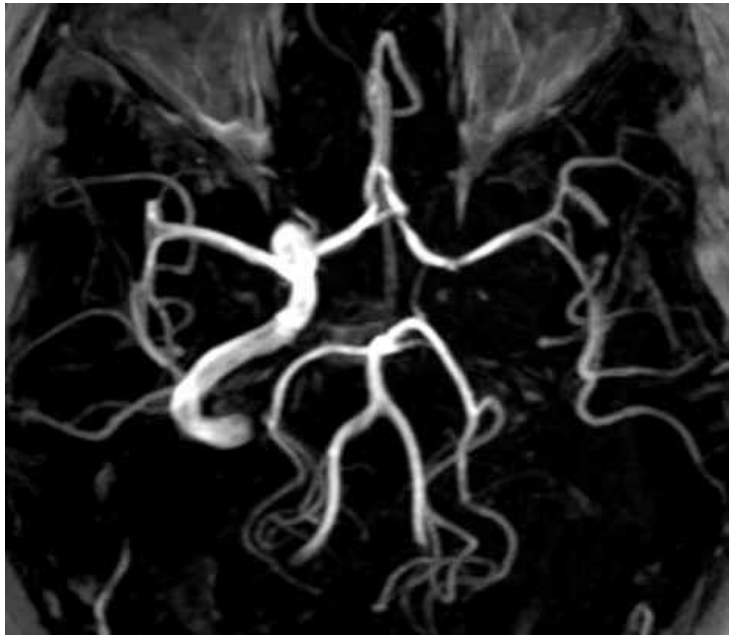

B

DOCTORS ACADEMY
BETTER EDUCATION. BETTER HEALTH.

Spot the arterial pathology

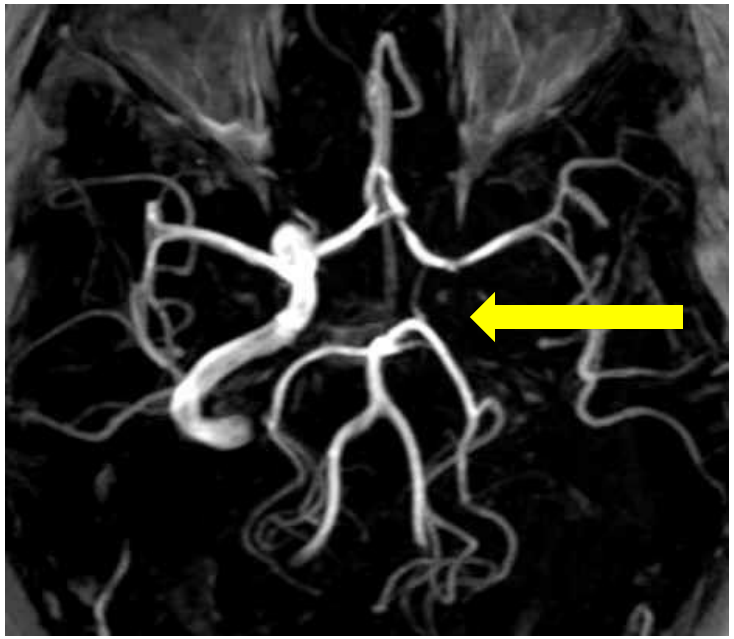

B - Absent ICA on the left

DOCTORS ACADEMY
BETTER EDUCATION. BETTER HEALTH.

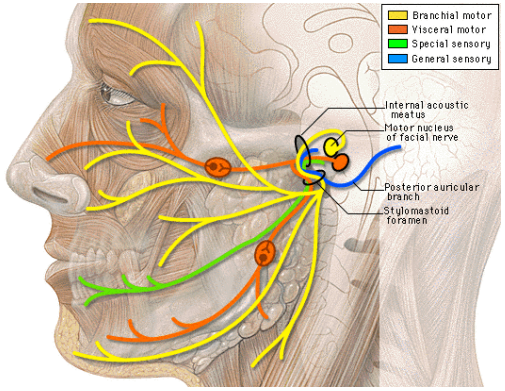

Facial nerve

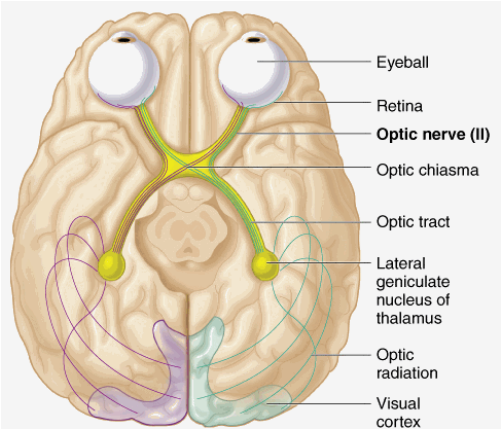

Optic nerve

Pick the odd one out based on parasympathetic nerve fibres.

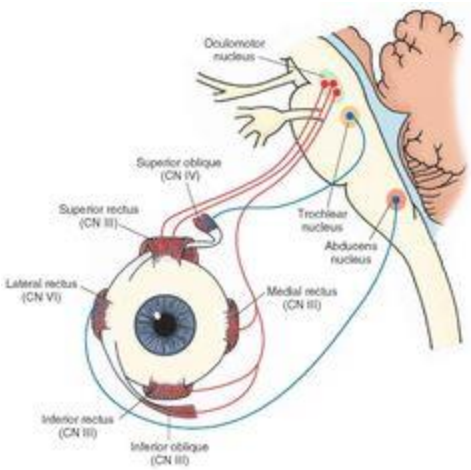

Occulomotor nerve

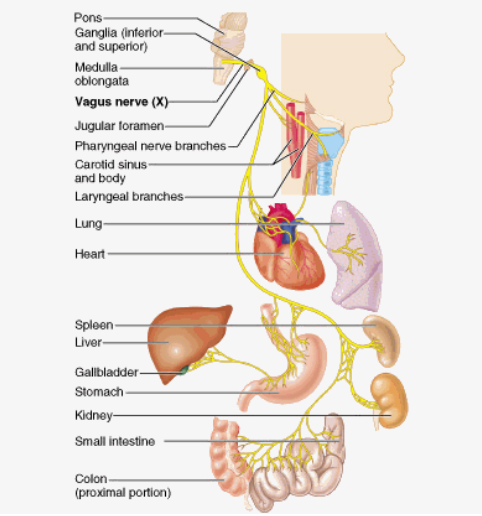

Vagus nerve

DOCTORS ACADEMY
BETTER EDUCATION. BETTER HEALTH.

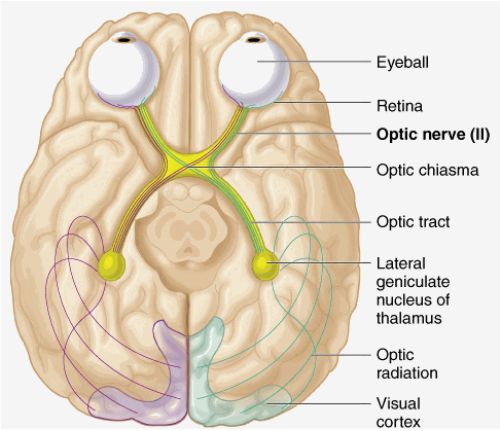

Optic nerve as all the other cranial nerves carry parasympathetic fibres.

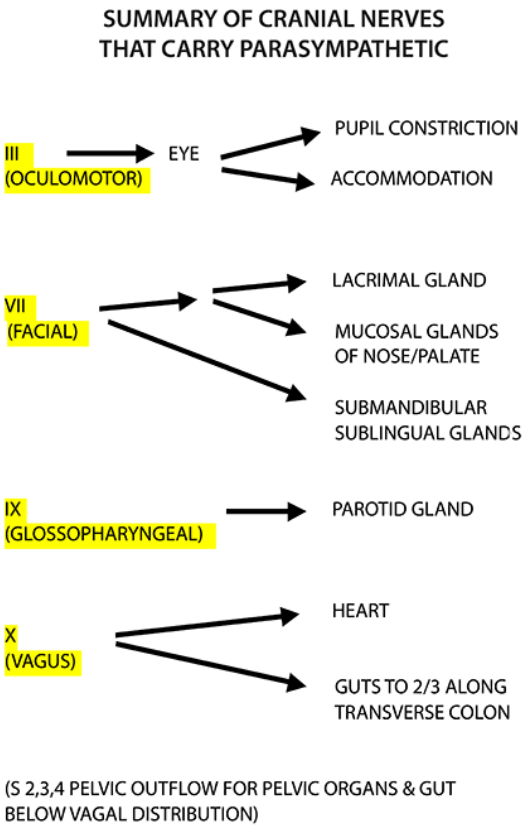

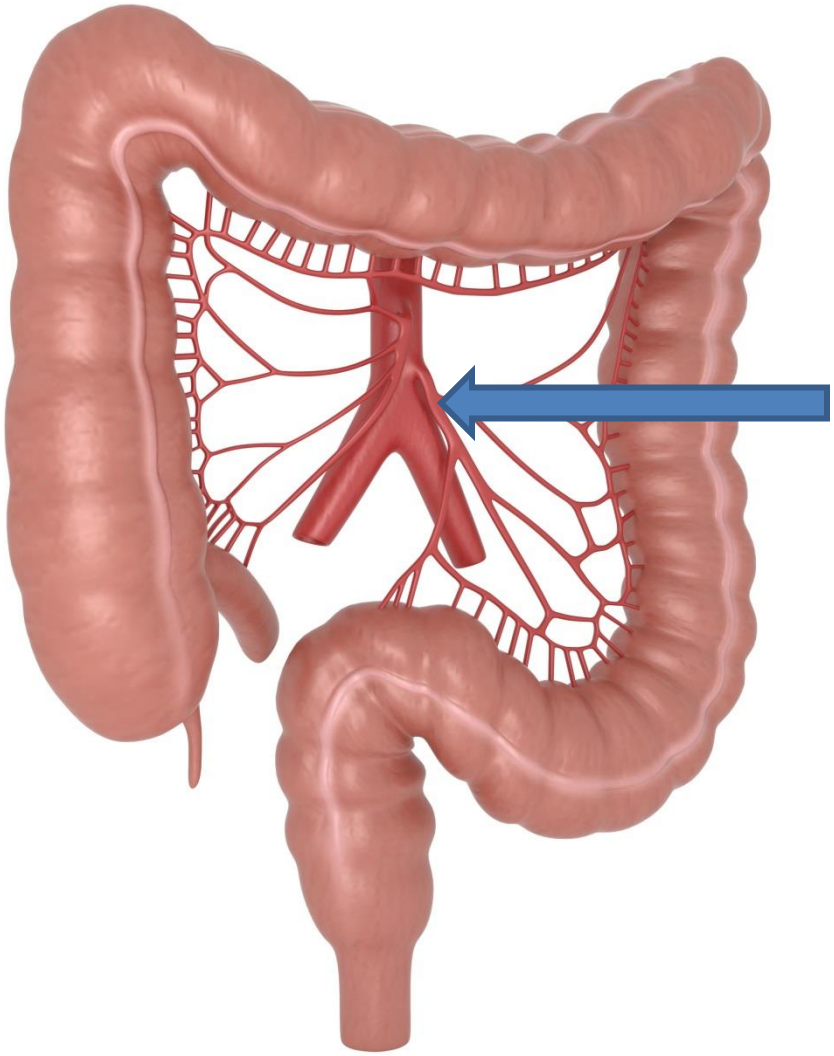

DOCTORS ACADEMY

BETTER EDUCATION. BETTER HEALTH.

Name this blood vessel.

DOCTORS ACADEMY
BETTER EDUCATION. BETTER HEALTH.

What is the clinical significance of the green line?

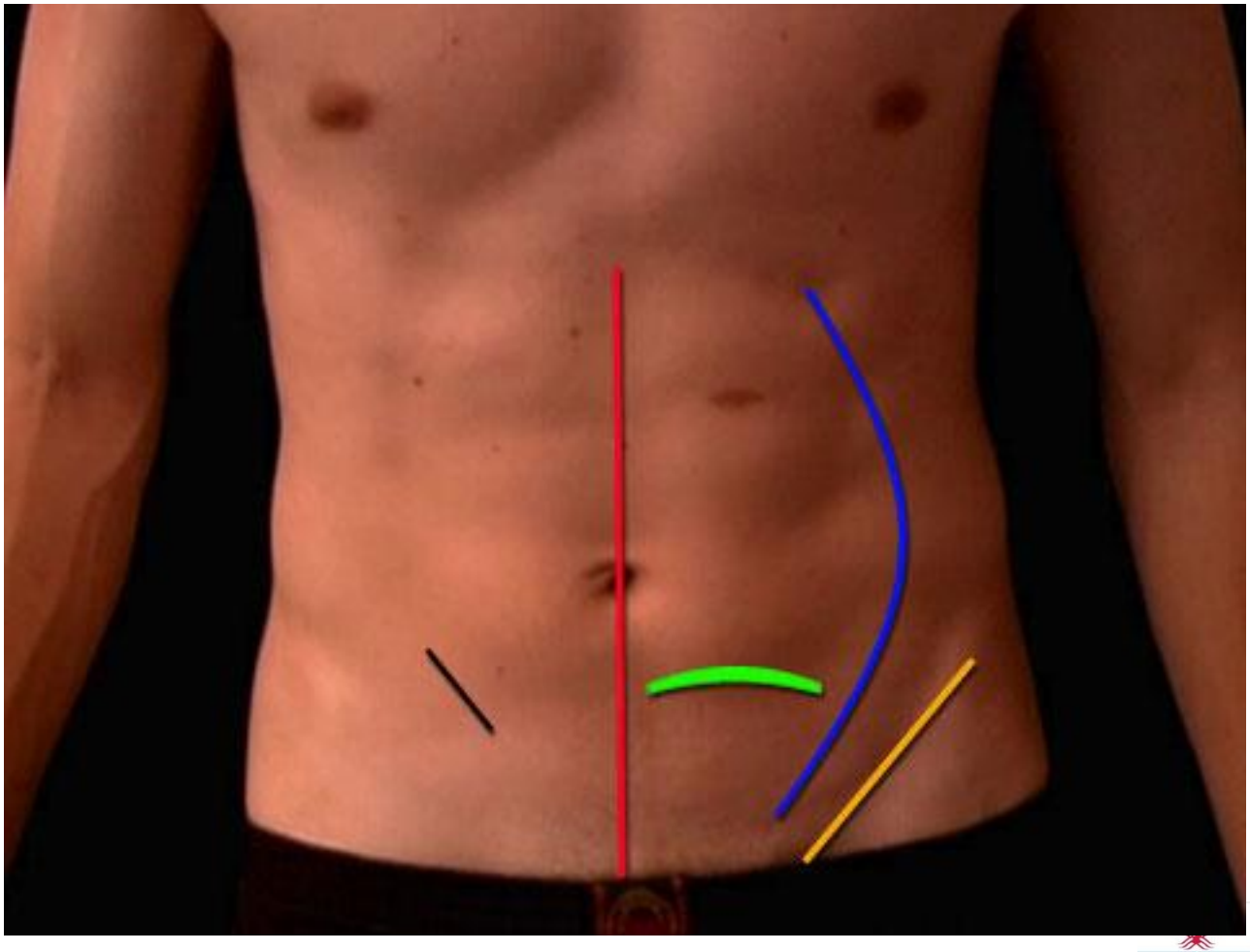

DOCTORS ACADEMY
BETTER EDUCATION. BETTER HEALTH.

Pick the odd one out based on analogue structures.

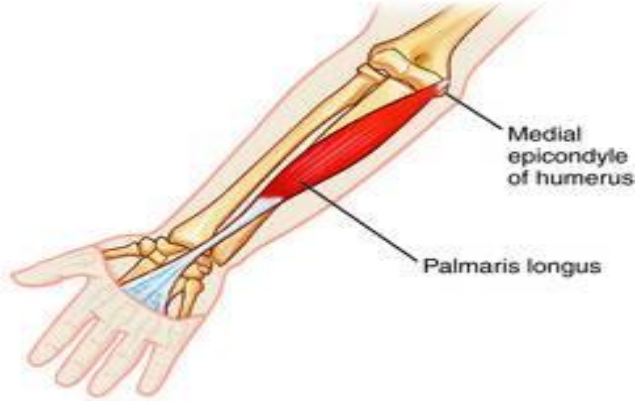

Palmaris longus

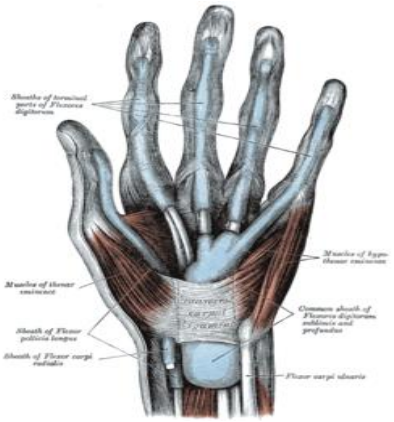

Flexor retinaculum

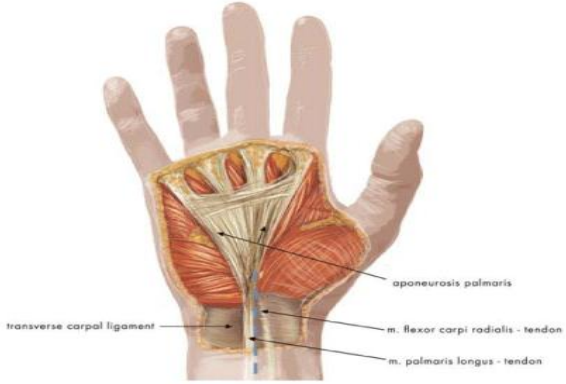

Palmar aponeurosis

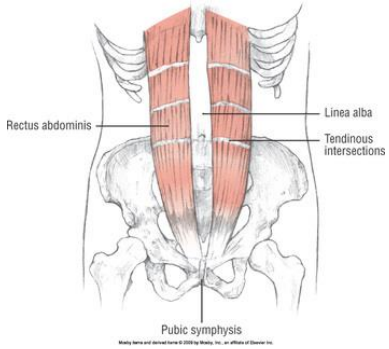

Rectus abdominis

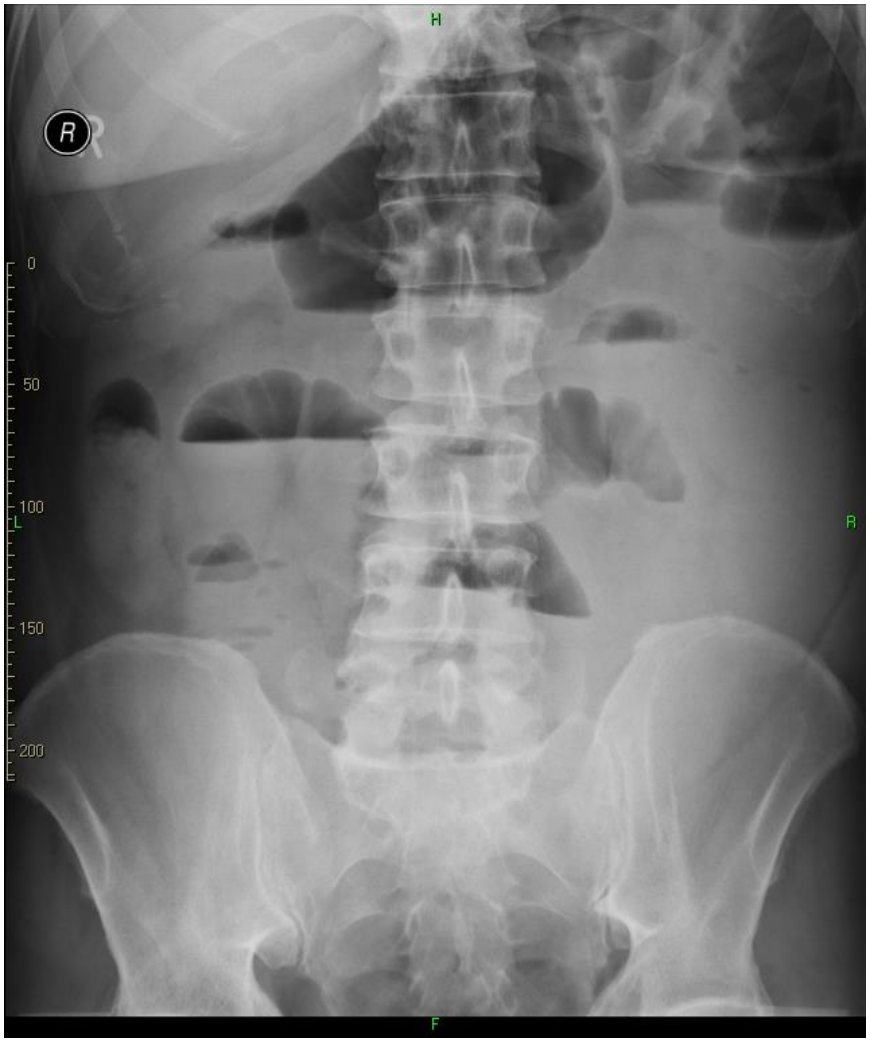

DOCTORS ACADEMY

BETTER EDUCATION. BETTER HEALTH.

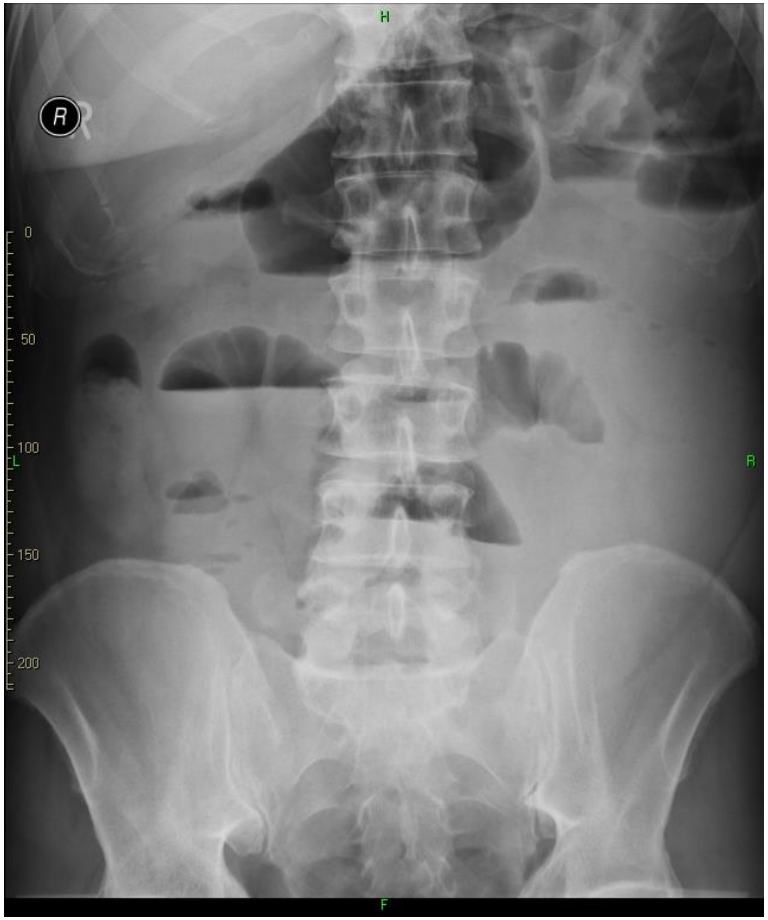

DOCTORS ACADEMY

BETTER EDUCATION. BETTER HEALTH.

A 64-year old lady presents with abdominal pain and vomiting. An emergency erect abdominal x-ray reveals the condition. What is your diagnosis?

Small intestinal obstruction – step ladder sign

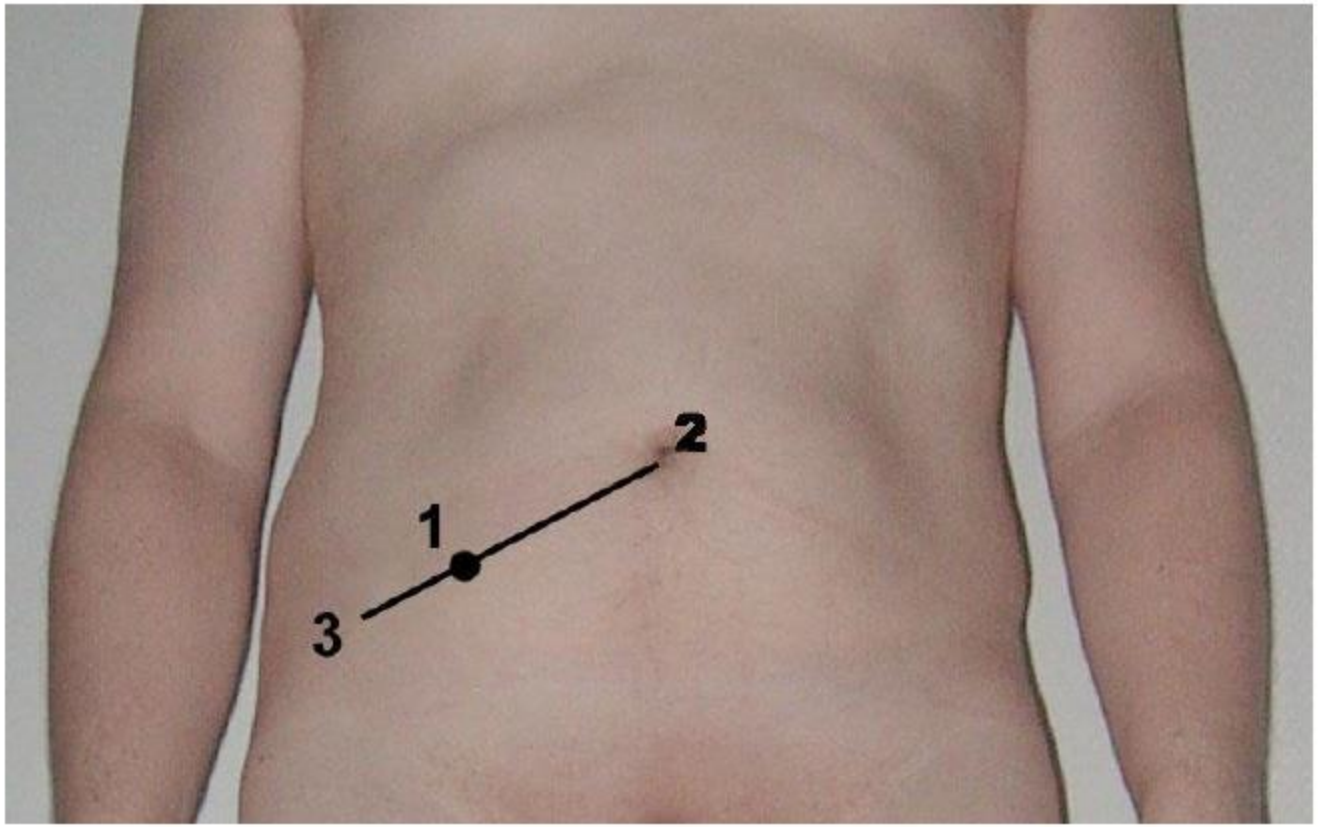

DOCTORS ACADEMY

BETTER EDUCATION. BETTER HEALTH.

Name the indicated point 1.

DOCTORS ACADEMY
BETTER EDUCATION. BETTER HEALTH.

Which nerve innervates this muscle.

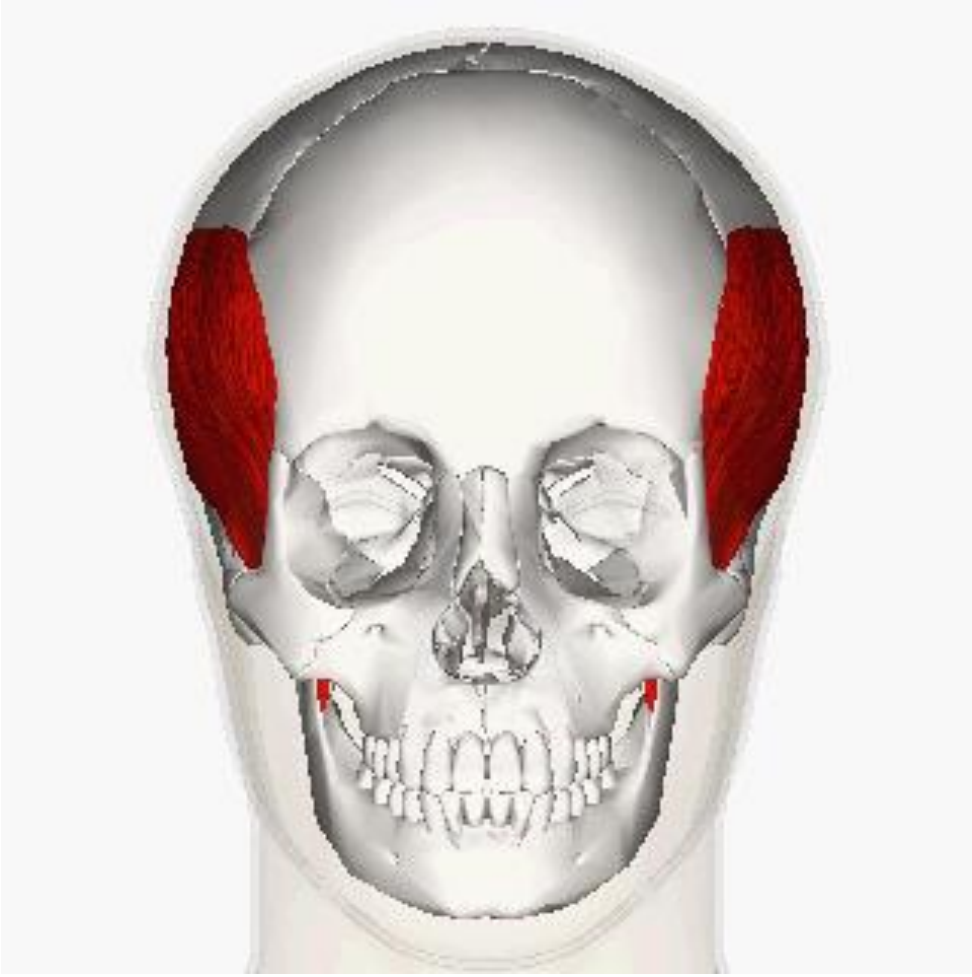

DOCTORS ACADEMY
BETTER EDUCATION. BETTER HEALTH.

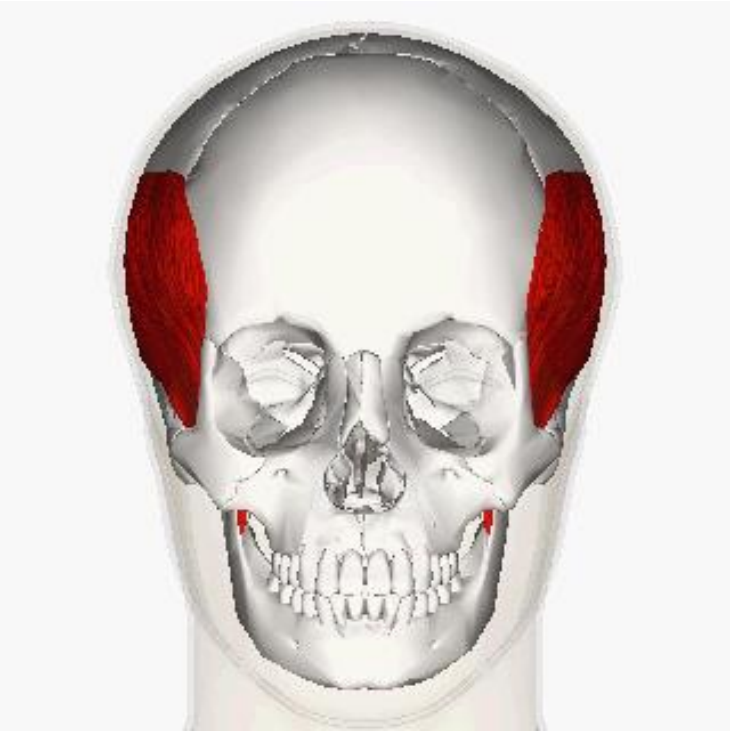

Mandibular Division of Trigeminal Nerve

DOCTORS ACADEMY
BETTER EDUCATION. BETTER HEALTH.

End of Sample Questions

Best of Luck in the Competition.

DOCTORS ACADEMY
BETTER EDUCATION. BETTER HEALTH.